ETH zürich

Networked Systems
ETH Zürich — seit 2015

Communication Networks

Prof. Laurent Vanbever

Exercise 11 – TCP congestion control

Congestion Control

11.1 Fairness

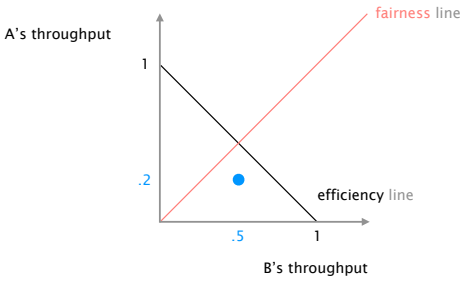

Are you getting a fair share?

Consider the situation in which two hosts, A and B, are concurrently using a 1 Mbps link with a Maximum Segment Size (MSS) of 100 kb.

Assuming that B starts with 500 kbps and A with 200 kbps (see left picture). Describe the evolution of the throughput of the two hosts when:

a) A and B rely on Additive Increase Multiplicate Decrease (AIMD).

b) A and B rely on Multiplicative Increase Additive Decrease (MIAD).

Assume now that only A is malicious, and wants to cheat congestion control to get more throughput. Describe two distinct ways A could do so and what would be the net effect on B's throughput.

11.

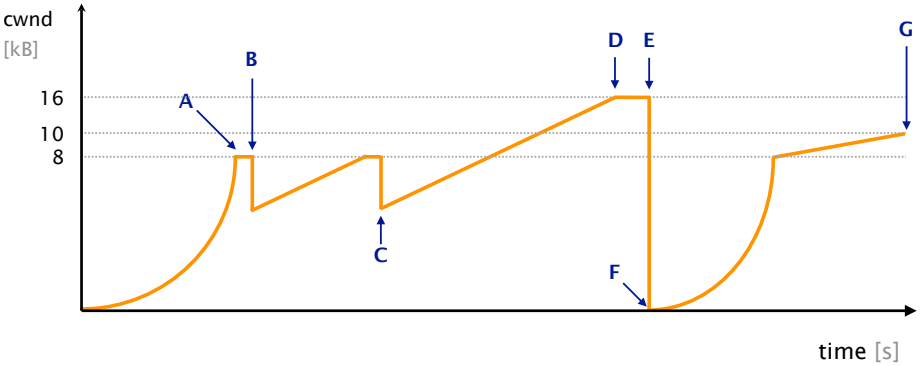

2 Congestion Window

Consider the following plot which depicts the evolution of the size of the TCP congestion window of the sender.

What kind of network conditions is this flow seeing?

Describe briefly:

a) What happens at point B?

b) Does the event happening at point B require the network to discard packets? Why or why not?

c) What happens at point E?

d) Does the event happening at point E require the network to discard packets? Why or why not?

Consider that the Maximum Segment Size (MSS) of the connection is 1 kB and the Round-Trip Time (RTT) between the two end points is 100 milliseconds. The sender opens the connection at time $t = 0$. Transmission delay in this network is negligible, so you should only consider the propagation delay in the following.

e) How much time has elapsed at point A?

f) How much time has elapsed *between* point C and D?

g) How much time has elapsed *between* point F and point G?

Briefly explain how come point D is higher than point B. Would you expect this to happen often?

11.3 Drawing practice (Exam Question 2018)

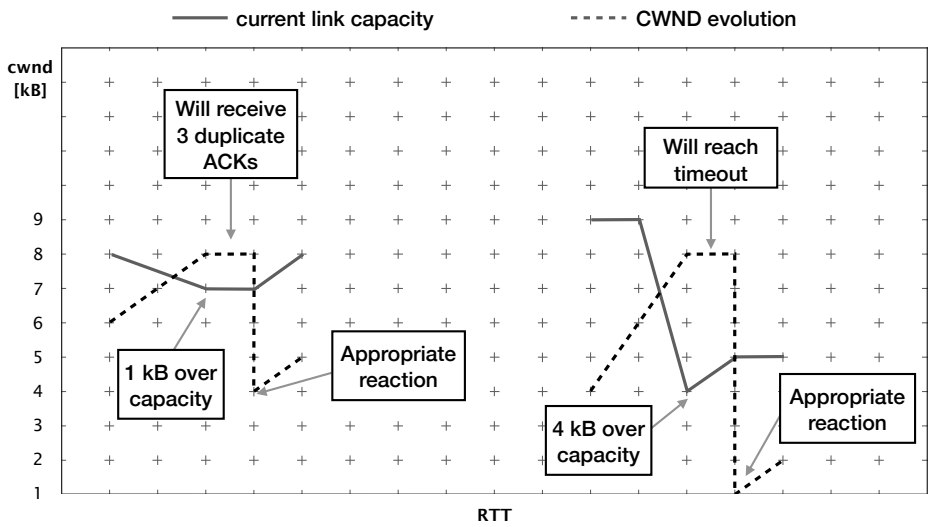

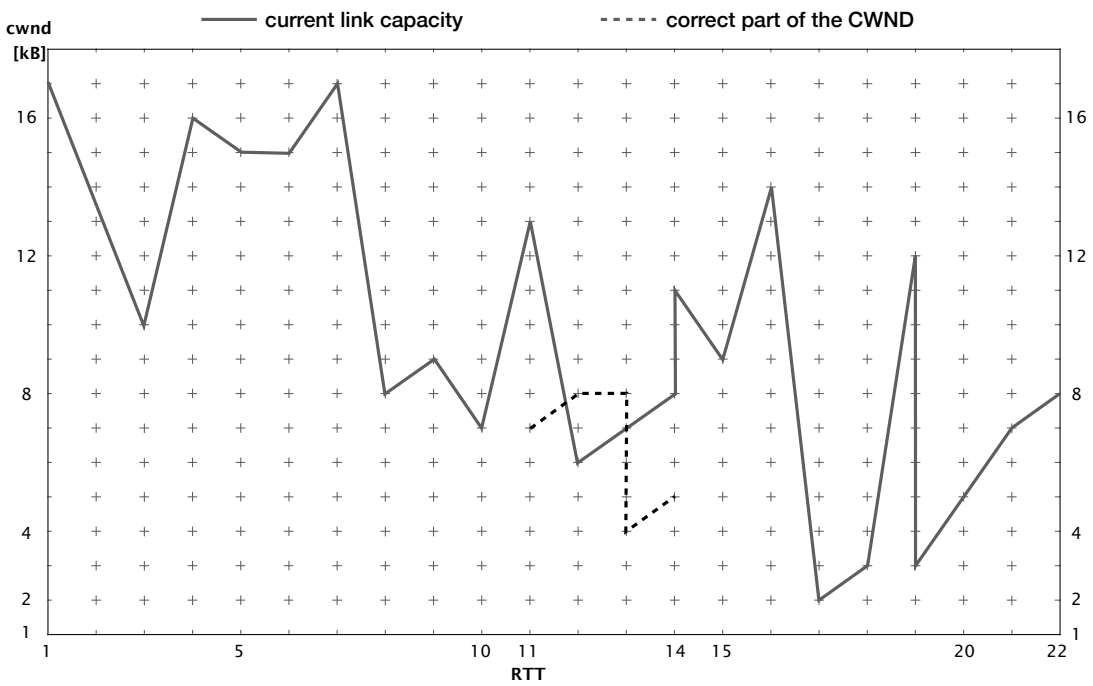

Reaction of the CWND (dashed line) if the current link capacity (continuous line) is exceed by at most 2 kB (left) or by more than 2 kB (right).

In this task, you will draw the Congestion Window (CWND) evolution in reaction to the available capacity of a link in a network. The CWND follows the well-known TCP congestion control algorithm using slow-start. Whenever the CWND value exceeds the current link capacity, the CWND algorithm will react in the following way:

1. The current CWND value is kept for the entire next RTT (no increase or decrease);

2a. If the current link capacity was exceeded by at most 2 kBs, the CWND algorithm will observe three duplicate ACKs during the next RTT and will react appropriately (see the figure above on the left);

2b. If the current link capacity was exceeded by more than 2 kBs, the CWND algorithm will reach its timeout during the next RTT and will react appropriately (see the figure above on the right right).

Draw the CWND evolution directly into the figure on the next page in reaction to the link capacity indicated with the continuous line. Start at the bottom left corner (RTT 1, CWND 1 kB) and assume that the CWND corresponds to a flow that just started, e.g. you are in the slow-start phase. You can stop once you reach RTT 22. To help you, a correct portion of the CWND is plotted between RTT 11 and 14 (dashed line).

current link capacity
correct part of the CWND
cwnd
[kB]
16
12
8
4
2
1
1
5
10
11
14
15
20
22
RTT